Foglio 1

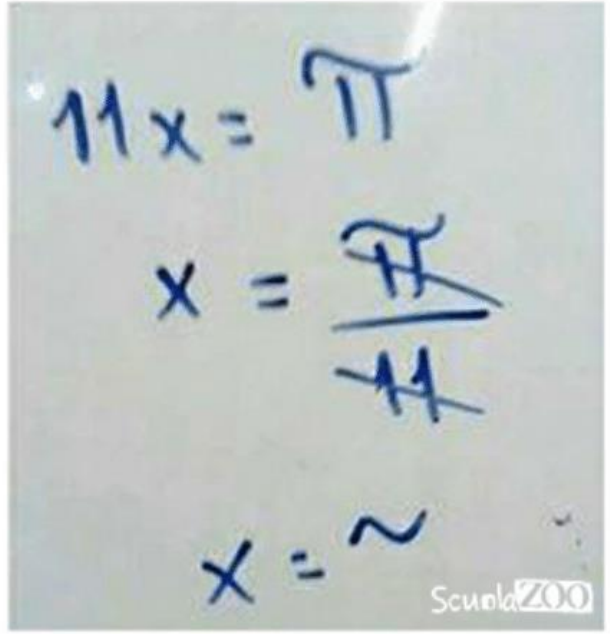
QUANDO TI SENTI SCARSO
IN MATEMATICA RICORDATI
CHE ESISTE GENTE COSÌ
11x = π
x = π/11
x = ~
ScuolaZOO

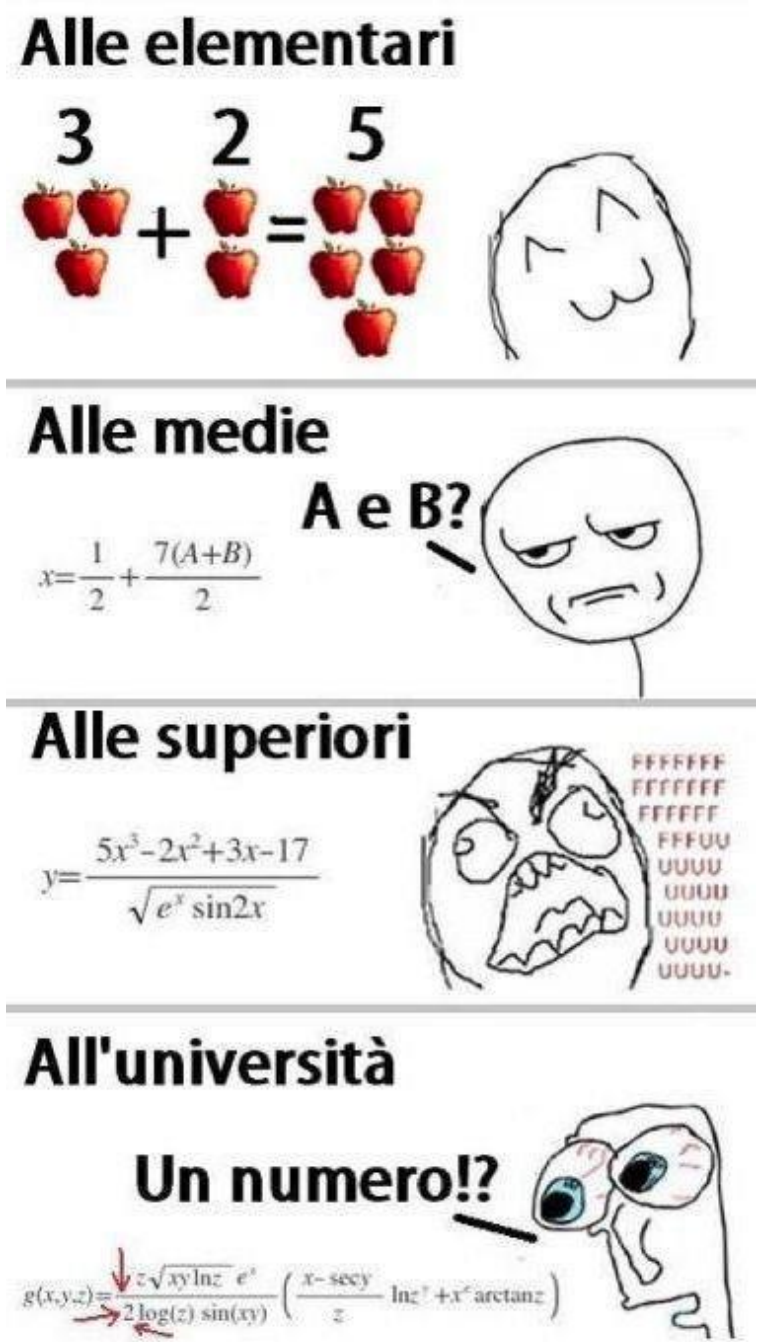
Alle elementari
3 2 5
Alle medie
A e B?
$x=\frac{1}{2}+\frac{7(A+B)}{2}$
Alle superiori
$y=\frac{5x^3-2x^2+3x-17}{\sqrt{e^x \sin 2x}}$
All'università

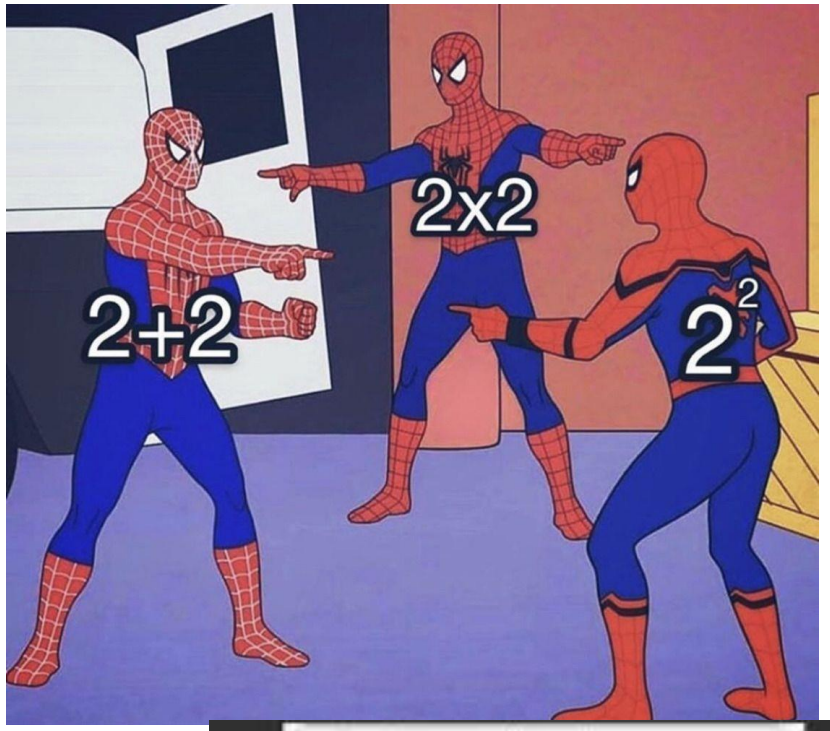

Un numero!?
$g(x,y,z)=\frac{z\sqrt{xy\ln z}\ e^x}{2\log(z)\sin(xy)}\left(\frac{x-\sec y}{z}\ln z^7+x^e\arctan z\right)$

2+2
2x2
2^2

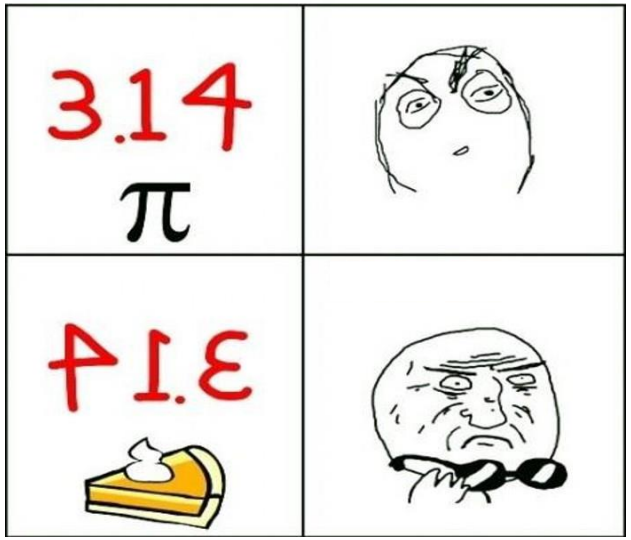
3.14
π
PI.E

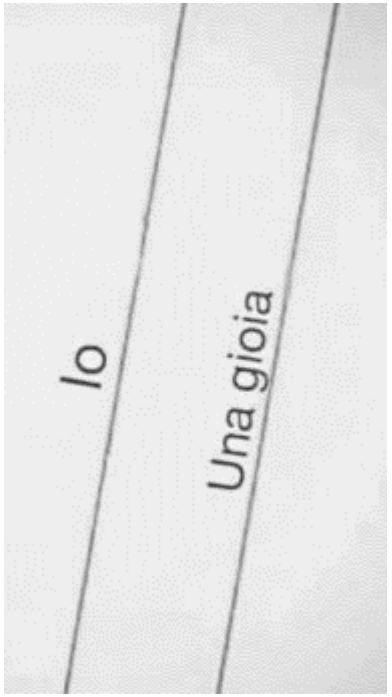
Io
Una gioia

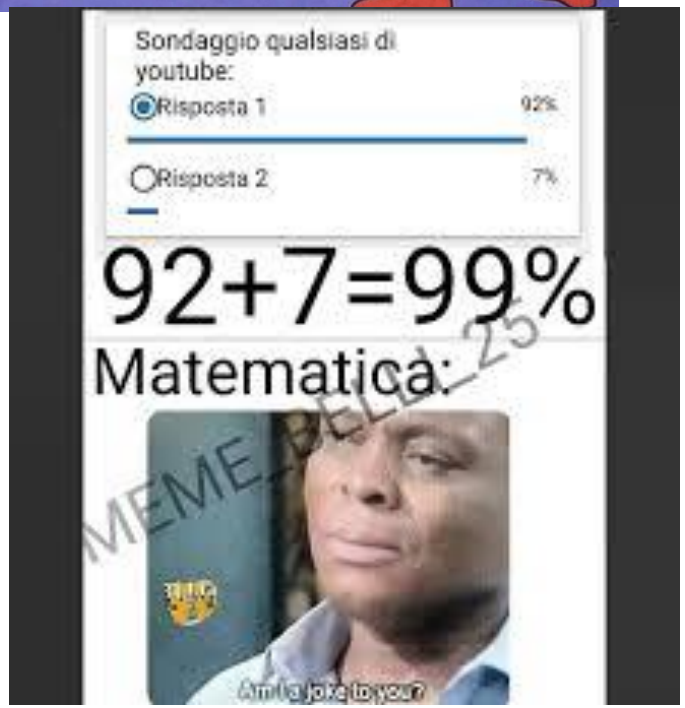
Sondaggio qualsiasi di youtube:
Risposta 1 92%
Risposta 2 7%
92+7=99%

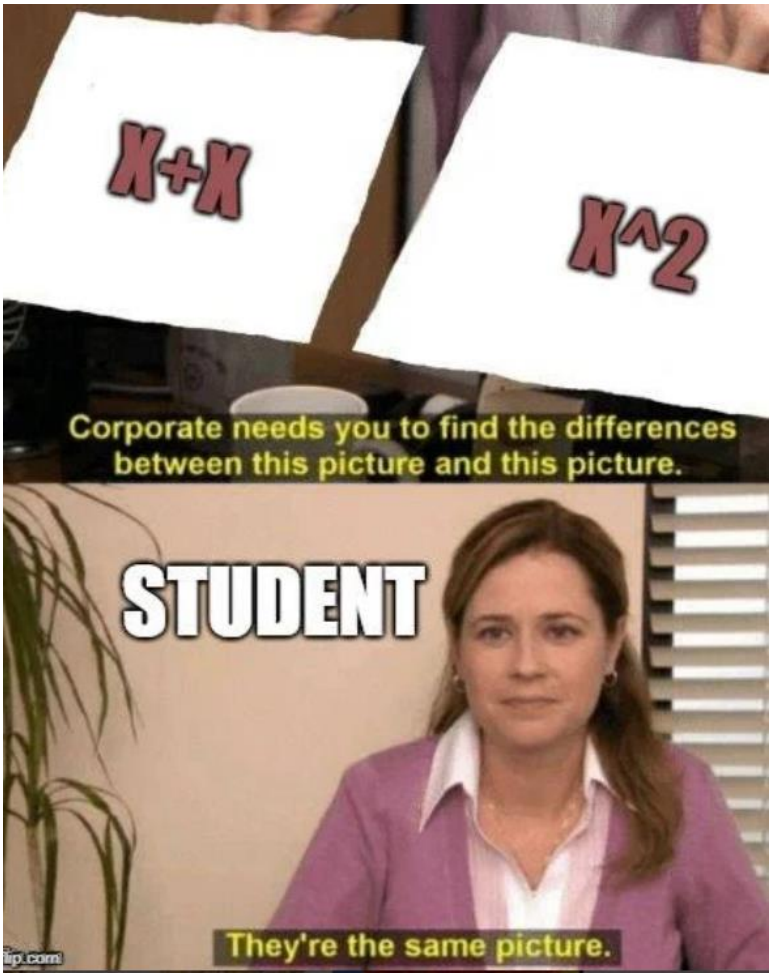

Matematica:
Am I a joke to you?

X+X
X^2

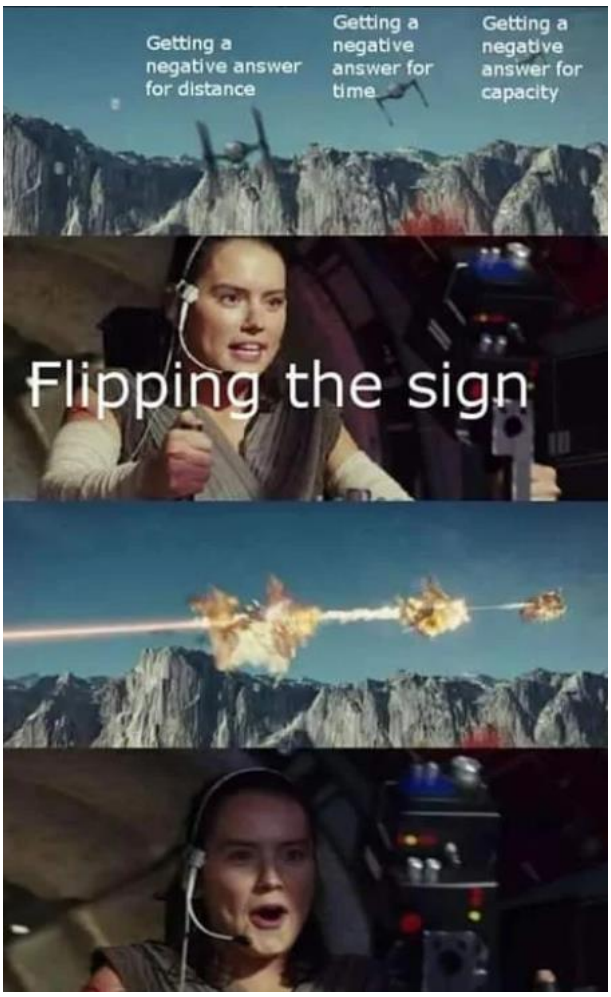

Corporate needs you to find the differences between this picture and this picture.
STUDENT
They're the same picture.

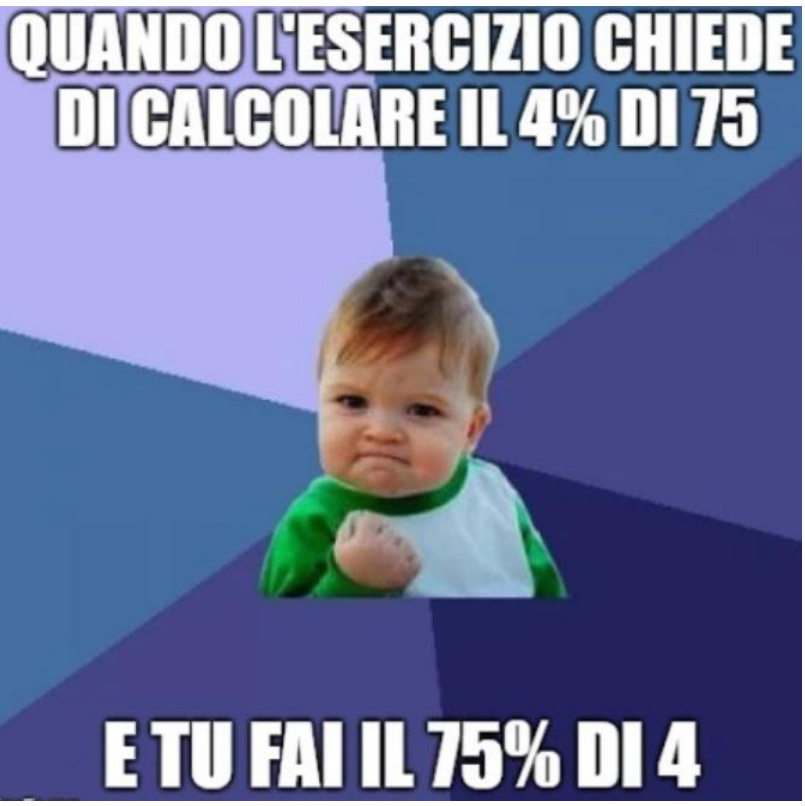

Getting a negative answer for distance
Getting a negative answer for time
Getting a negative answer for capacity
Flipping the sign

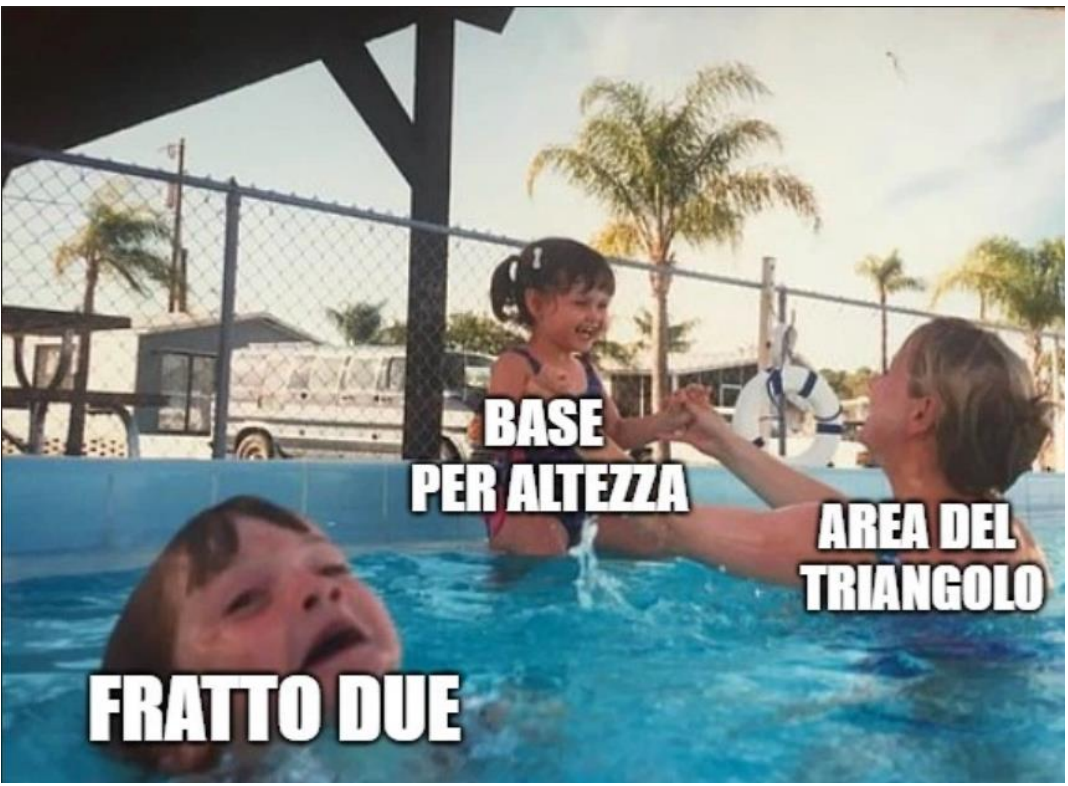

QUANDO L'ESERCIZIO CHIEDE DI CALCOLARE IL 4% DI 75
E TU FAI IL 75% DI 4

Foglio 2

BASE PER ALTEZZA
AREA DEL TRIANGOLO
FRATTO DUE

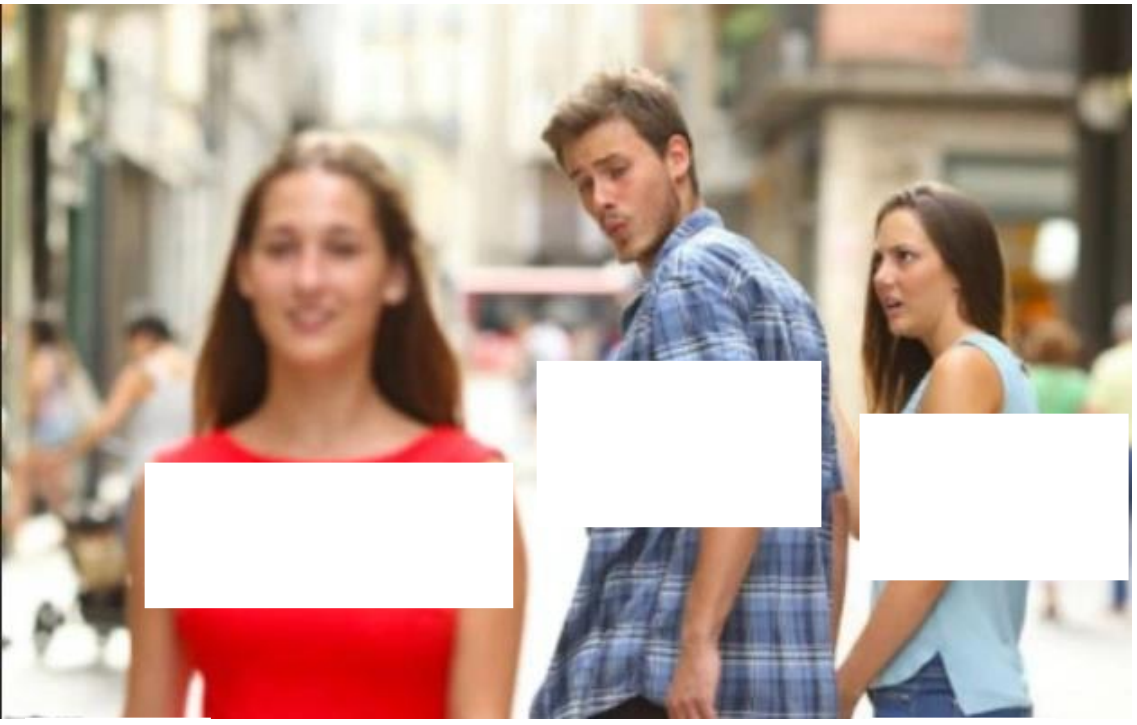

Foglio 3

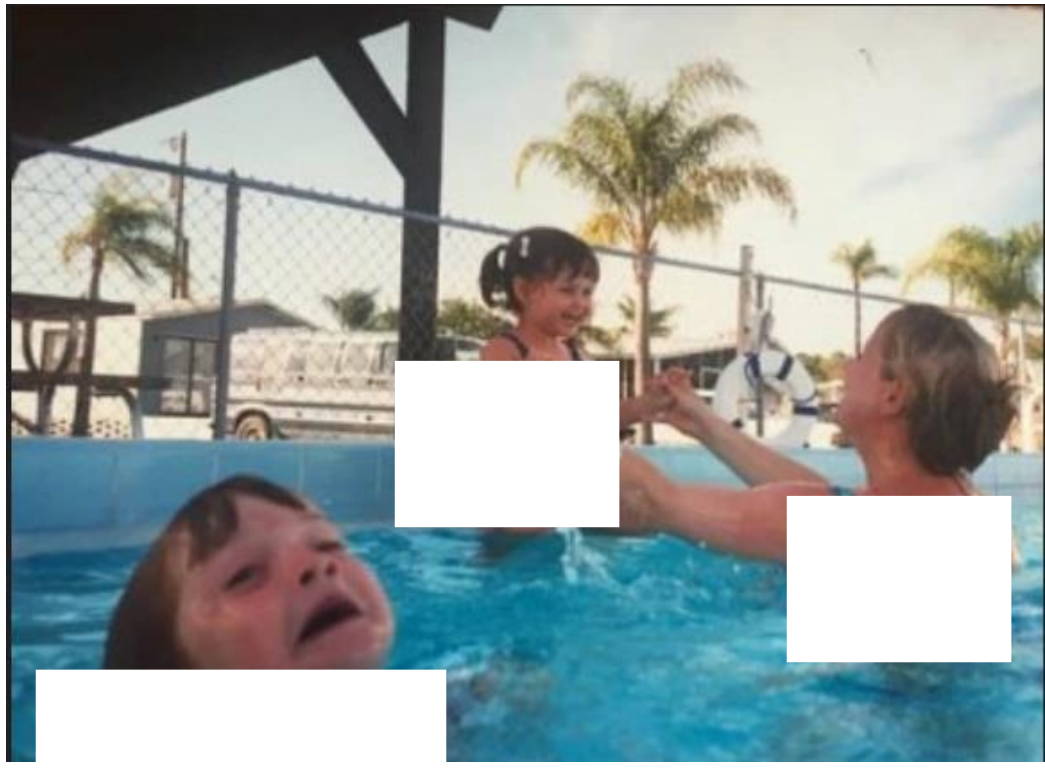

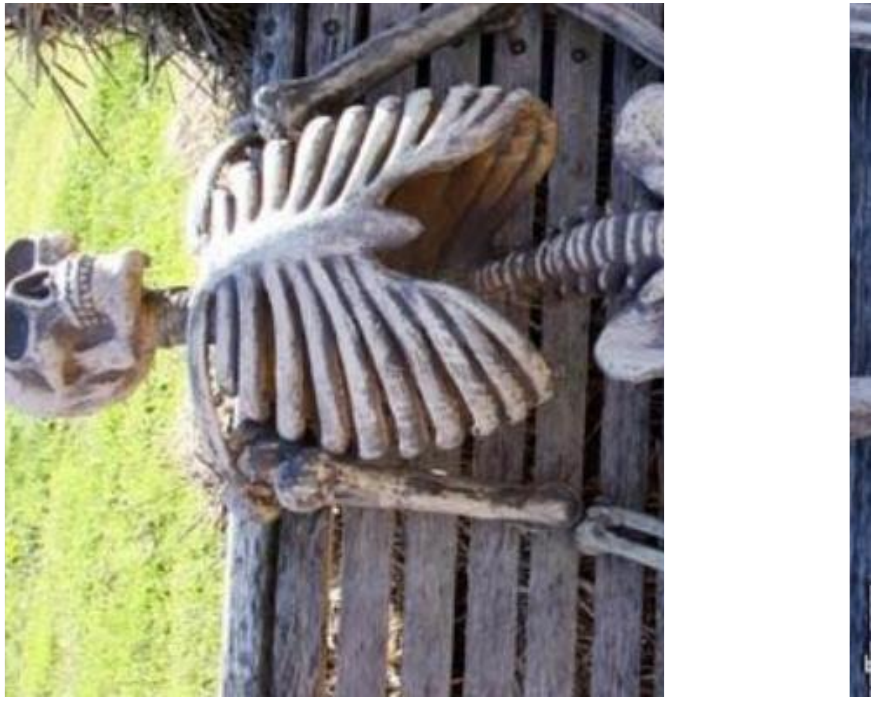

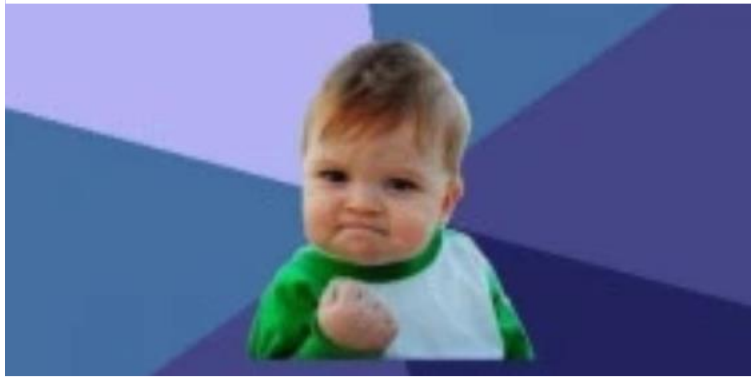